DIODES

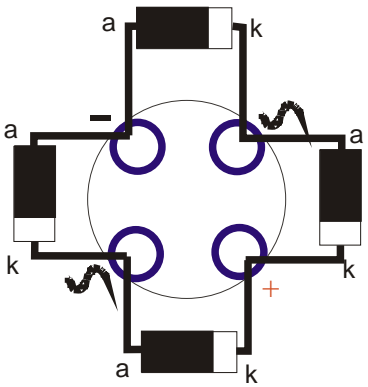

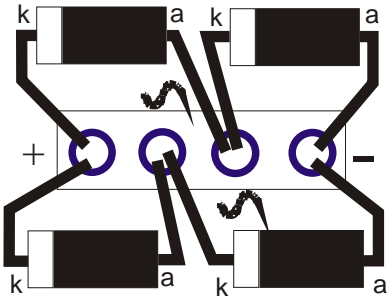

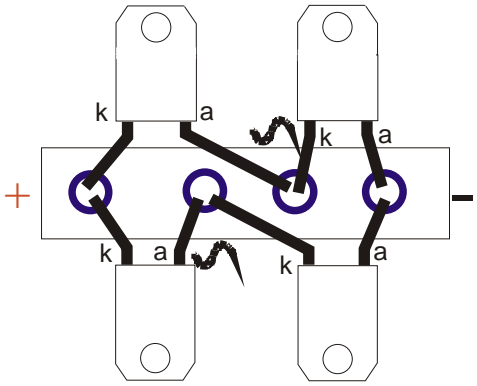

Diagrams show the arrangement for replacing bridge rectifiers with diodes. Pls note well that you check the leadouts of the diodes and identify which is the anode and the cathode.

– DC negative terminal of the bridge rectifer

+ DC positive terminal of the bridge rectifer

AC voltage input of the bridge rectifer

a Anode of diode

k Cathode of diode

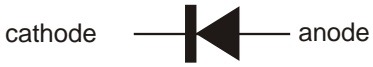

MUR4100E
MUR1100E
11DQ10

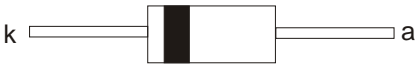

MUR860
MUR8100E

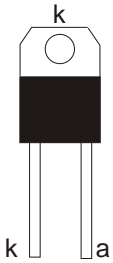

8TQ100

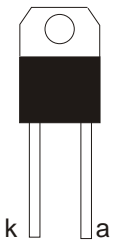

BYW80200

NB these have 2 diodes in each package

10CTQ150

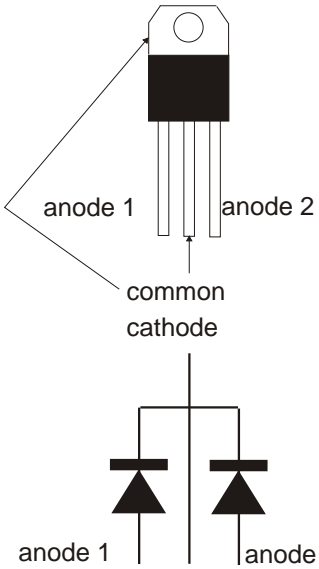

MBRB20200CT

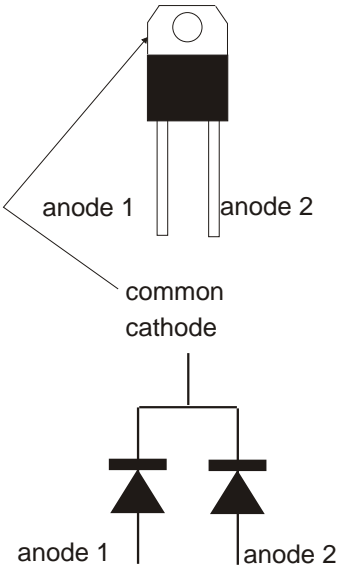